White Rose Maths

Year 1 - Summer - Block 3

Position & Direction

Are these statements correct?
Is there more than one answer?
Explain how you know.

The shape has made a quarter turn.

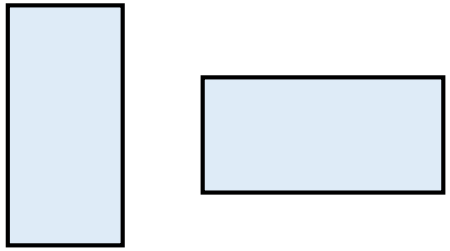

The shape has made a half turn.

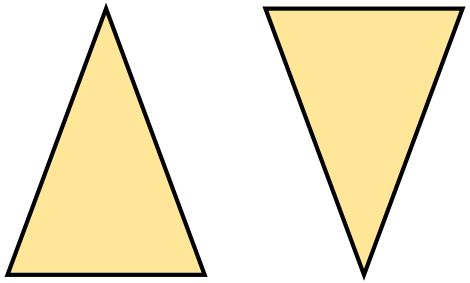

The shape has made a three-quarter turn.

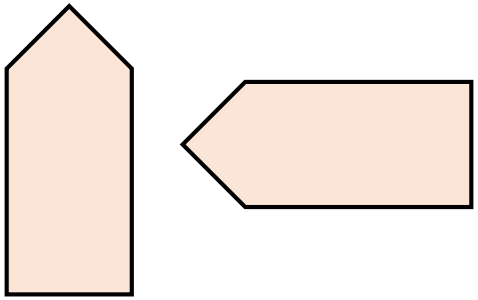

© White Rose Maths 2019

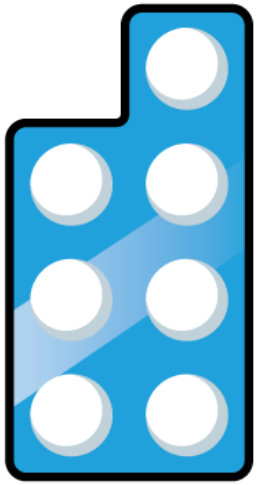

Alex turns her number shape and it finishes facing this direction.

What direction could it have started facing?

What turn could it have made?

© White Rose Maths 2019

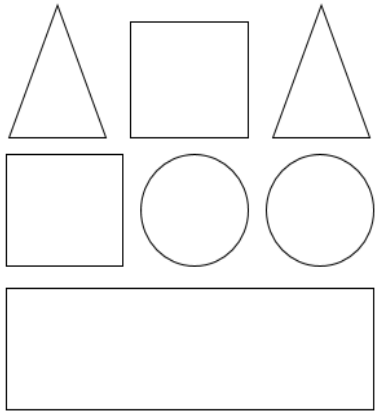

Use the clues to colour the shapes.

- The circle in the middle is blue.
- The circle on the right is red.
- The shape up from the right circle is green.
- The shape down from the circles is green.
- The square to the left of the green triangle is red.
- The four-sided shape up from the rectangle is blue.
- The triangle on the left is red.

© White Rose Maths 2019

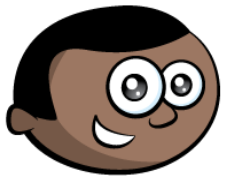

Mo

The pink doughnuts are on the left.

The pink doughnuts are on the right.

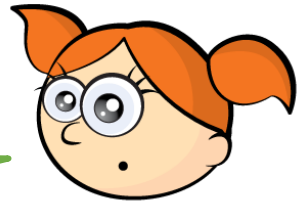

Alex

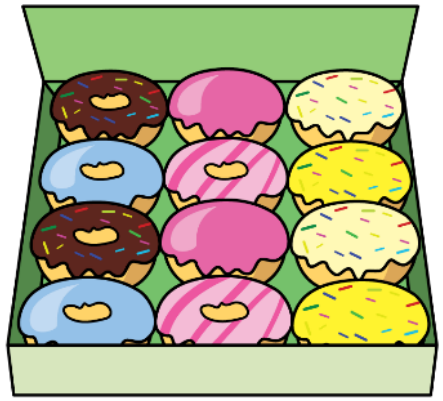

Who is correct?
Explain how you know.

© White Rose Maths 2019

Whitney	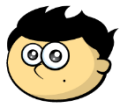 Jack	
	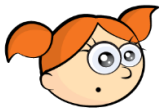	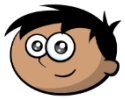
	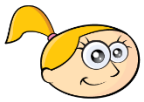	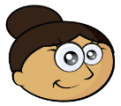 Dora

Jack is directly above Alex.
Eva is directly below Alex.
_____ is to the right of Eva.
There is no-one above Amir.
What are the missing names?
Add people to complete the grid and describe where they are.

© White Rose Maths 2019

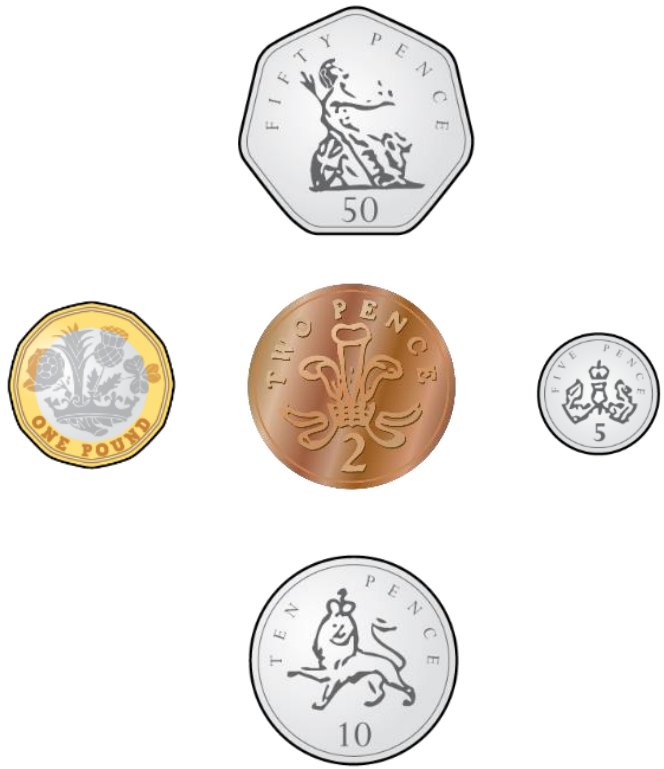

How many different ways can you describe the position of the 2p coin?

© White Rose Maths 2019